Sixths - ID - Drill #2

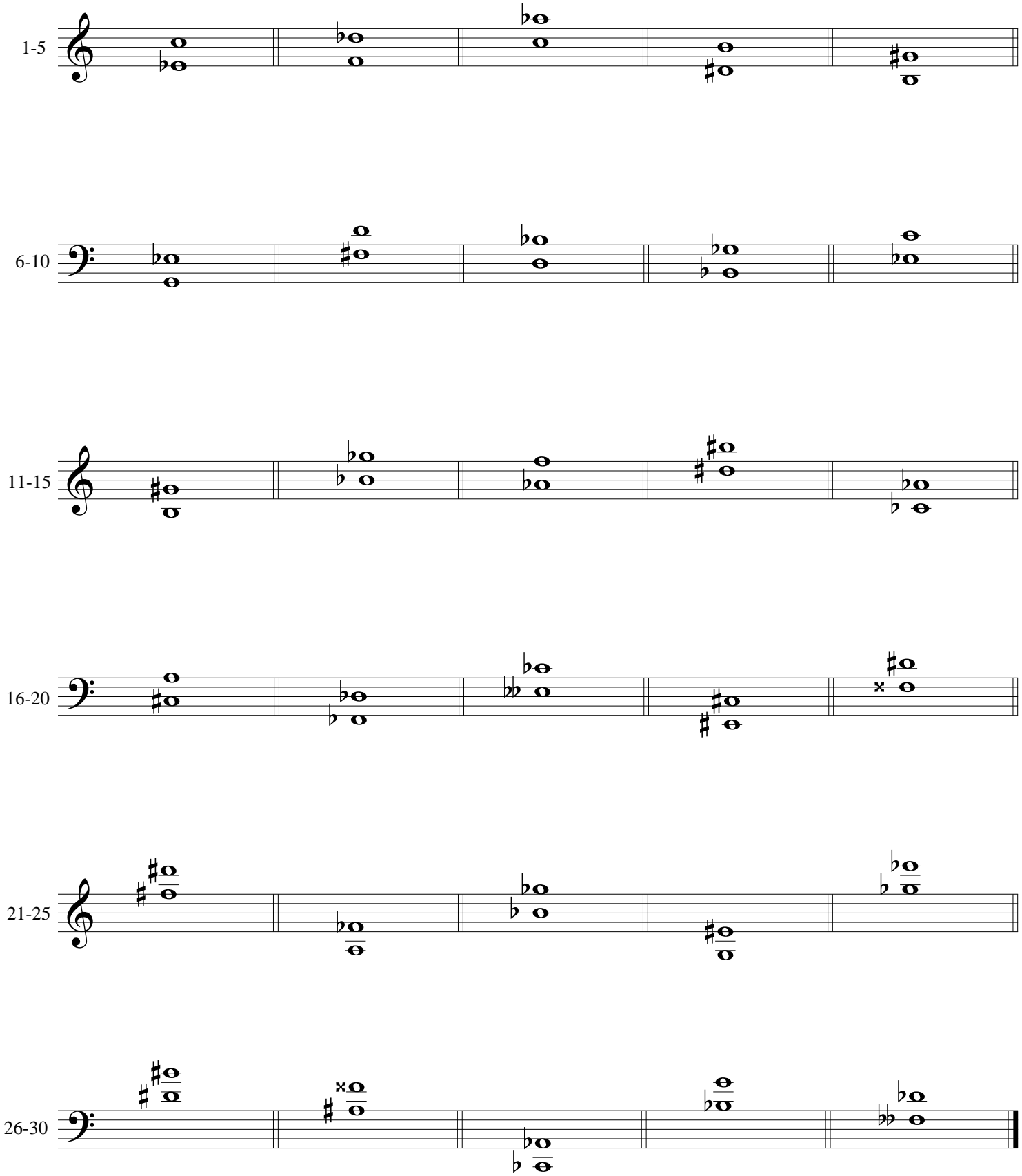

Identify each interval as M (major) or m (minor).